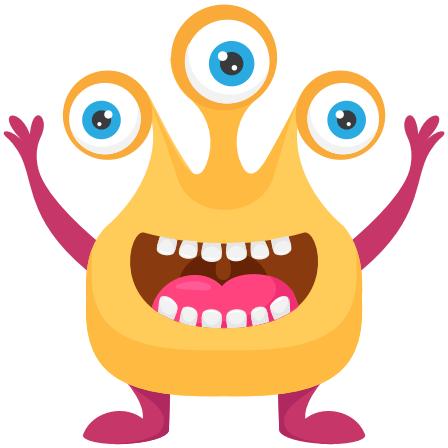

3 + 3 =

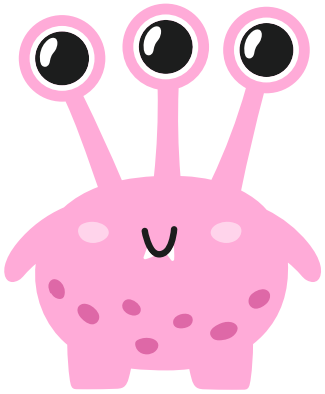

5 - 1 =

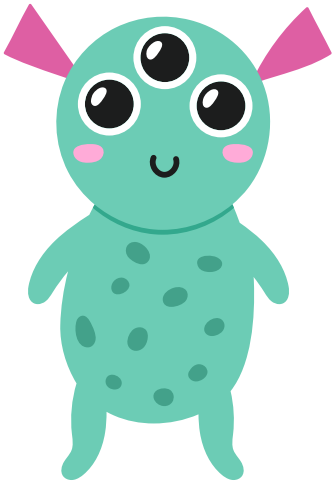

6 - 2 =

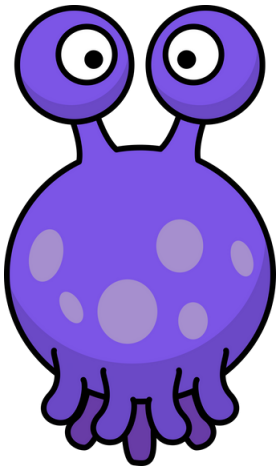

4 + 2 =

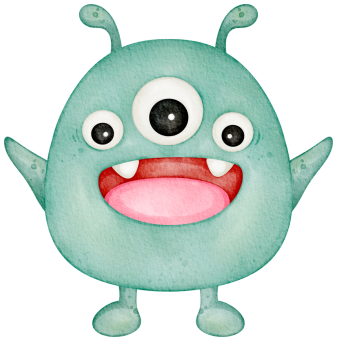

8 - 1 =

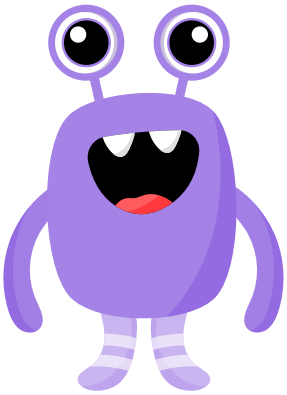

2 - 2 =

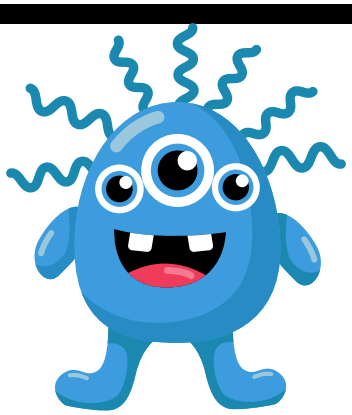

4 - 3 =

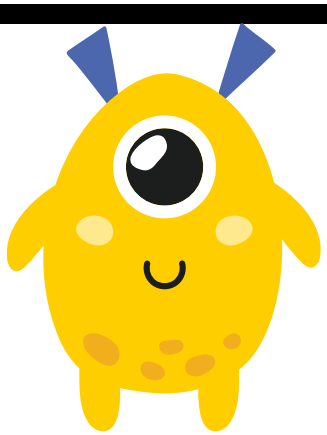

7 + 1 =

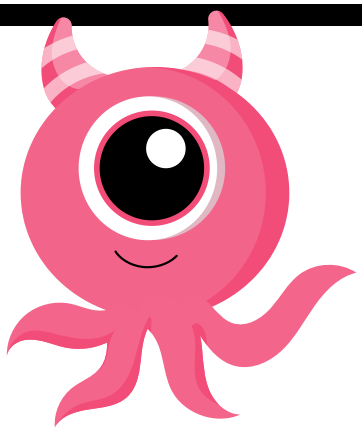

8 - 2 =

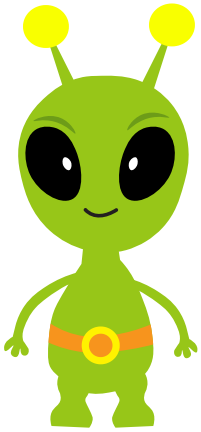

1 + 3 =

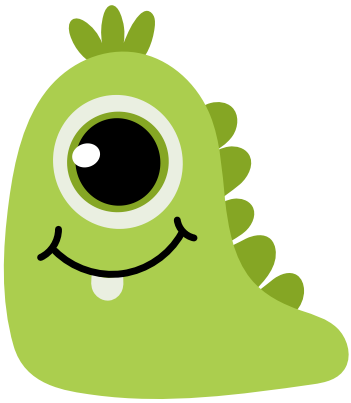

2 + 3 =

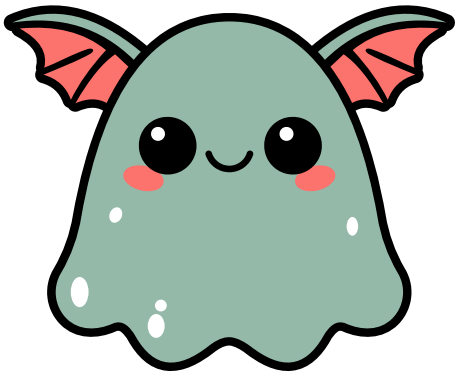

5 - 2 =

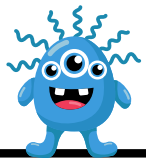	
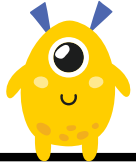	
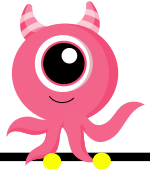	
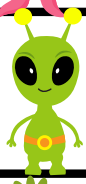	
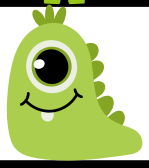	
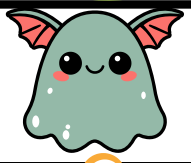	
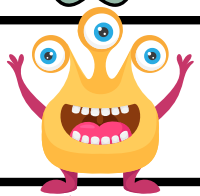	
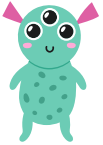	
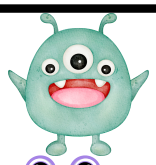	
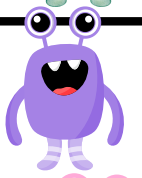	
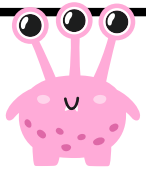	

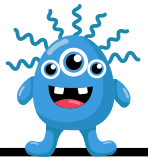	
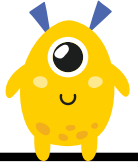	
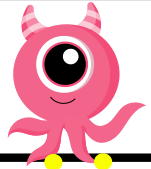	
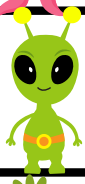	
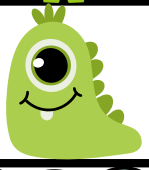	
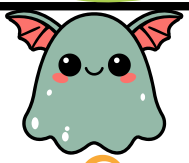	
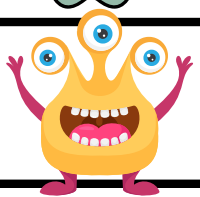	
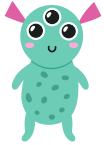	
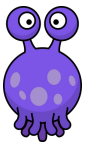	
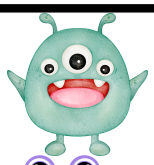	
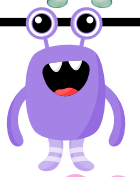	
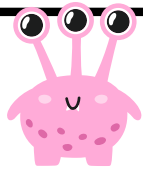	